Analogue Time – Quarter Past

What's the time?

Draw hands on the clocks to show the time. Remember to draw a short hand to show hours and a long hand to show minutes. Try to point the hands as accurately as you can.

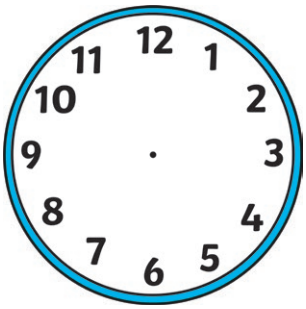
quarter past 2

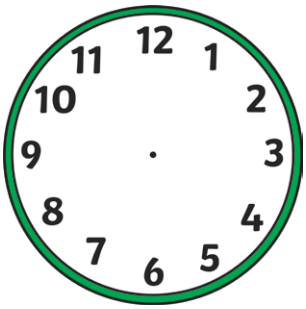
quarter past 5

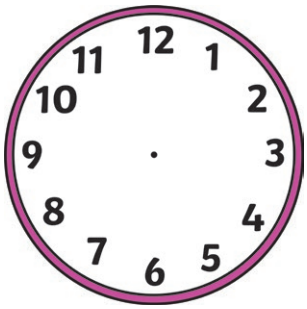
quarter past 10

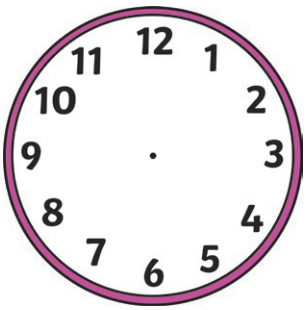
quarter past 8

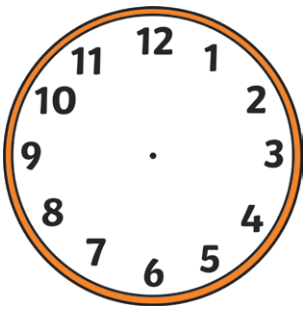
quarter past 12

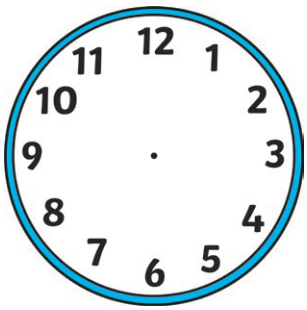
quarter past 3

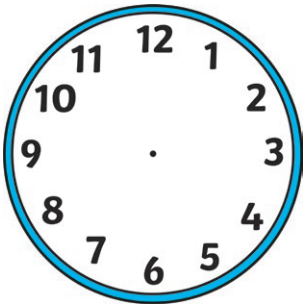
quarter past 9

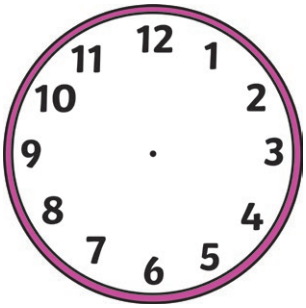
quarter past 7

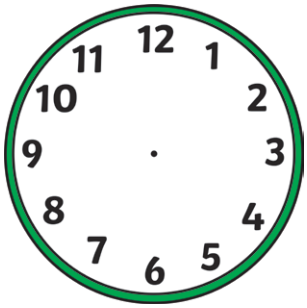
quarter past 1

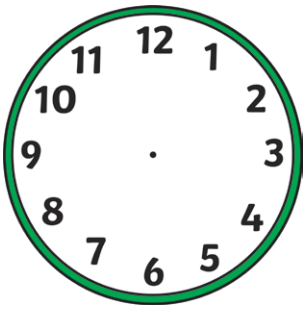
quarter past 4

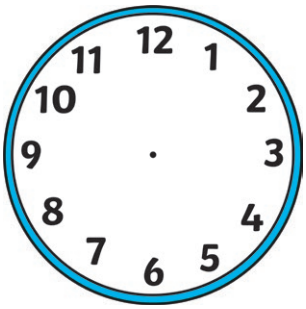
quarter past 11

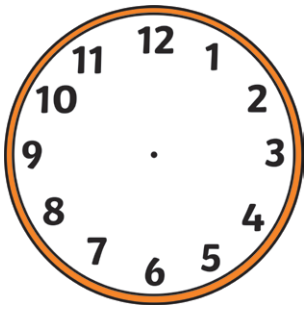
quarter past 6

Analogue Time – Quarter Past **Answers**

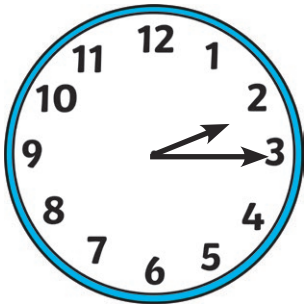
quarter past 2

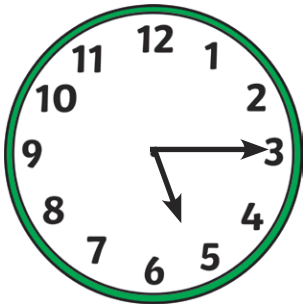
quarter past 5

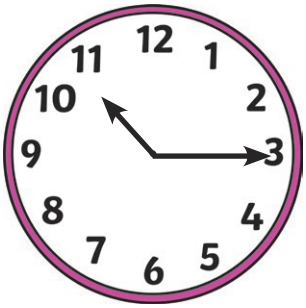
quarter past 10

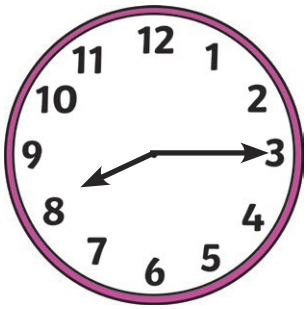
quarter past 8

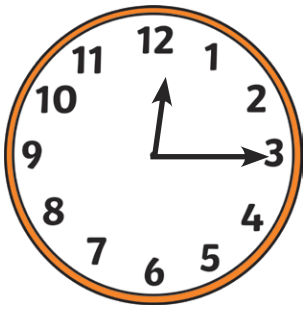
quarter past 12

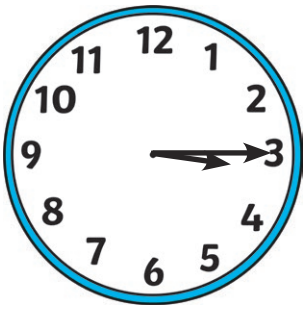
quarter past 3

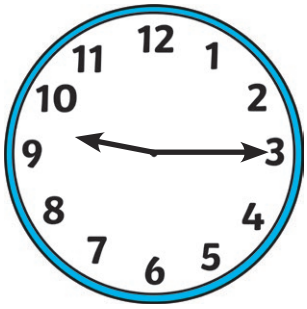
quarter past 9

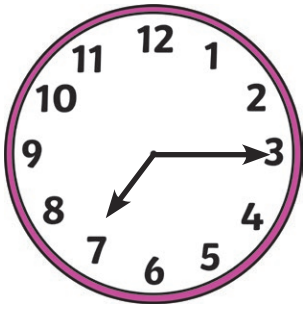
quarter past 7

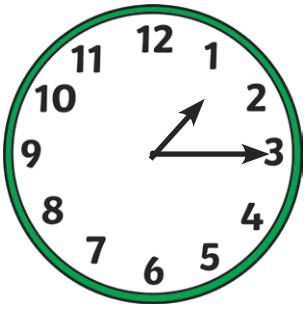
quarter past 1

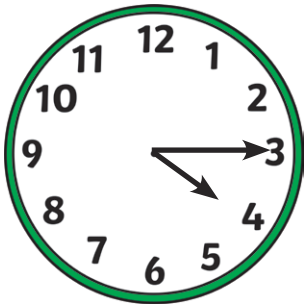
quarter past 4

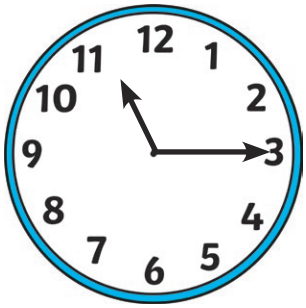
quarter past 11

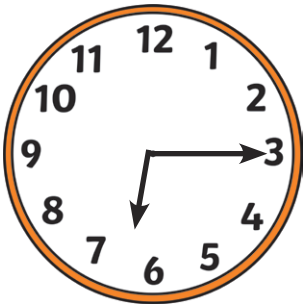
quarter past 6