Analogue Time – Quarter To

What's the time?

Draw hands on the clocks to show the time. Remember to draw a short hand to show hours and a long hand to show minutes. Try to point the hands as accurately as you can.

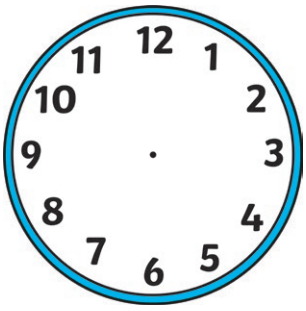
quarter to 2

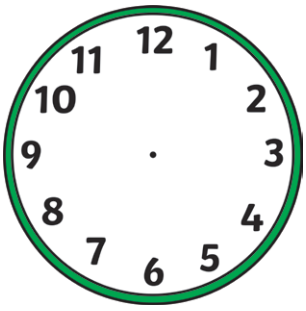
quarter to 5

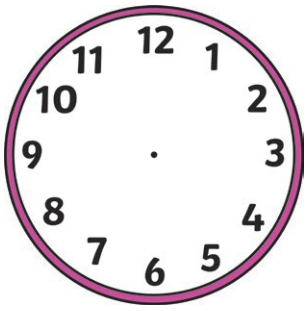
quarter to 10

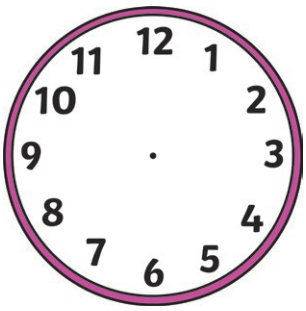
quarter to 8

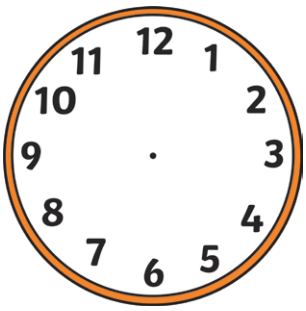
quarter to 12

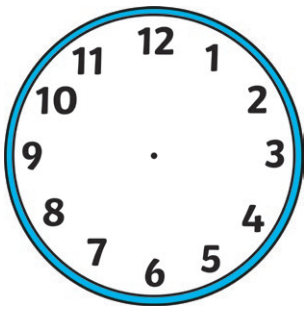
quarter to 3

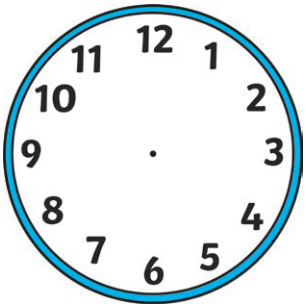
quarter to 9

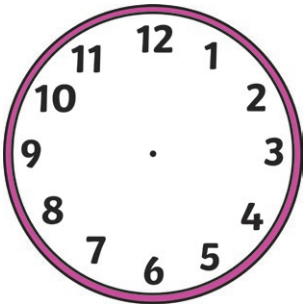
quarter to 7

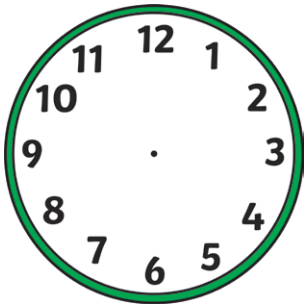
quarter to 1

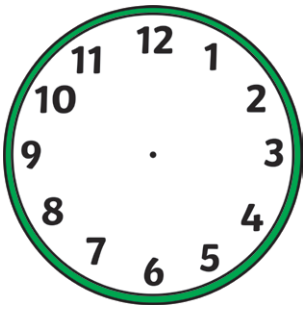
quarter to 4

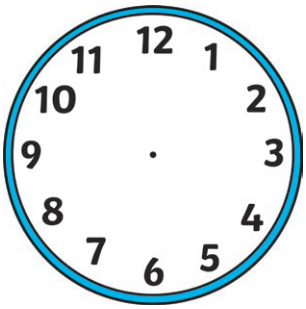
quarter to 11

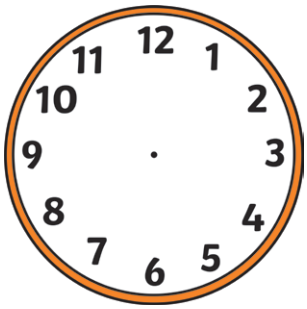
quarter to 6

Analogue Time – O'clock **Answers**

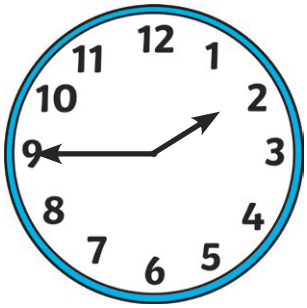
quarter to 2

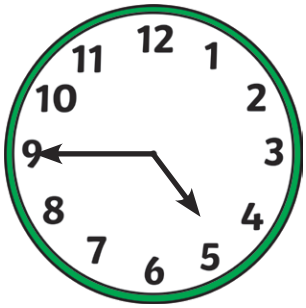
quarter to 5

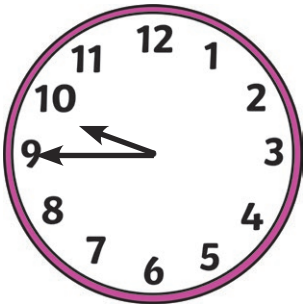
quarter to 10

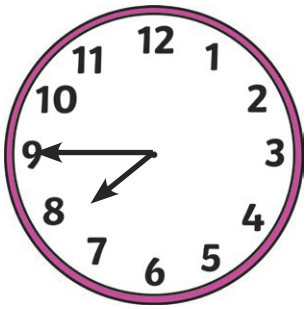
quarter to 8

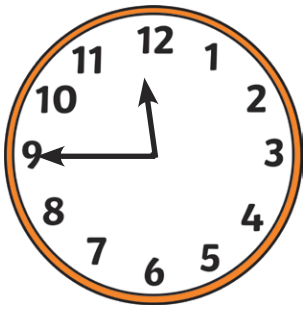
quarter to 12

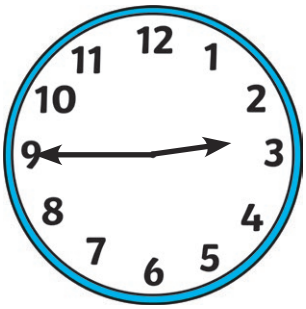
quarter to 3

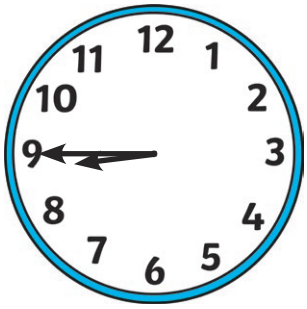
quarter to 9

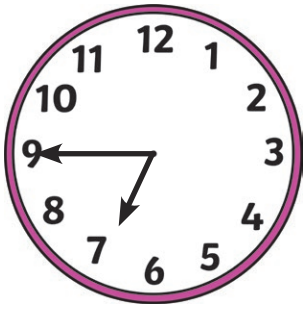
quarter to 7

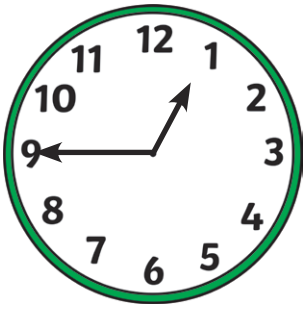
quarter to 1

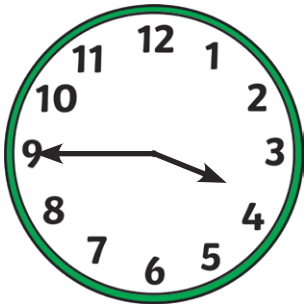
quarter to 4

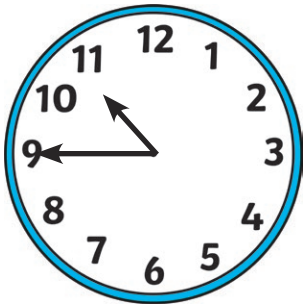
quarter to 11

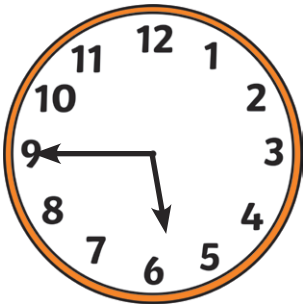
quarter to 6